Maths Home Learning

Week Beginning 08.11.2021

This week…

- Day 1 – Recapping numbers to 5.
- Day 2 – One more
- Day 3 – One more
- Day 4 -One more
- Day 5 -One more

Day 1

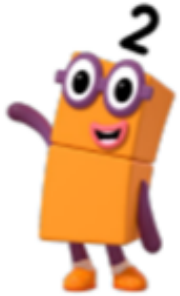

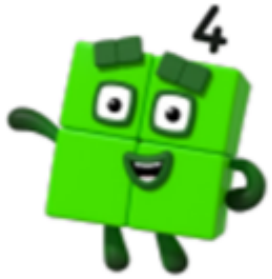

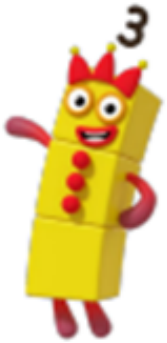

Recapping numbers to 5.

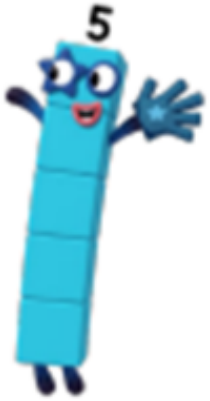

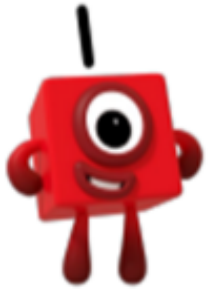

Can you count to 5?

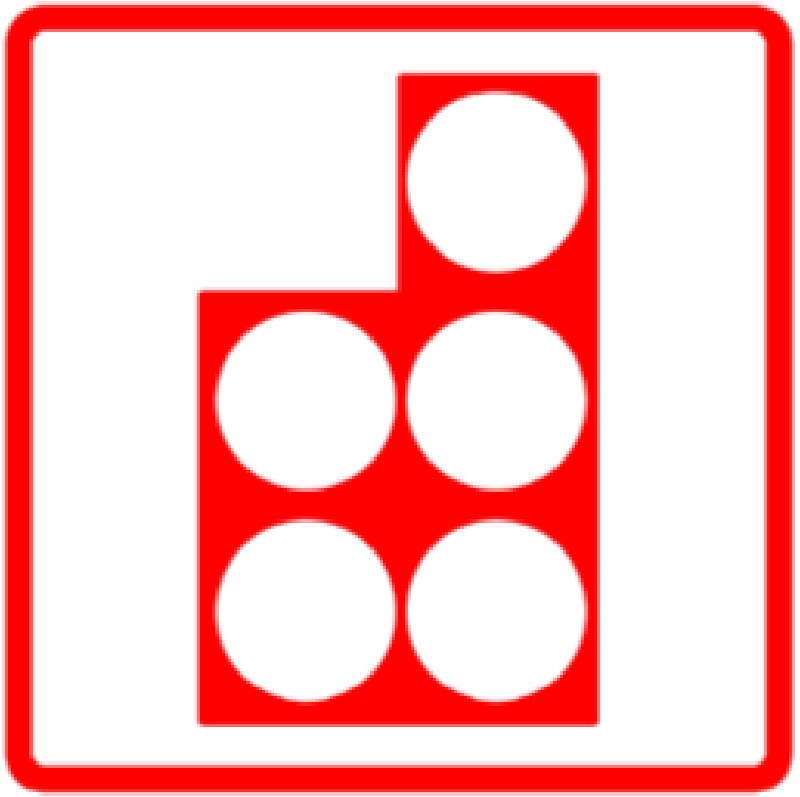

What numicon piece is this?

Can you write this number?

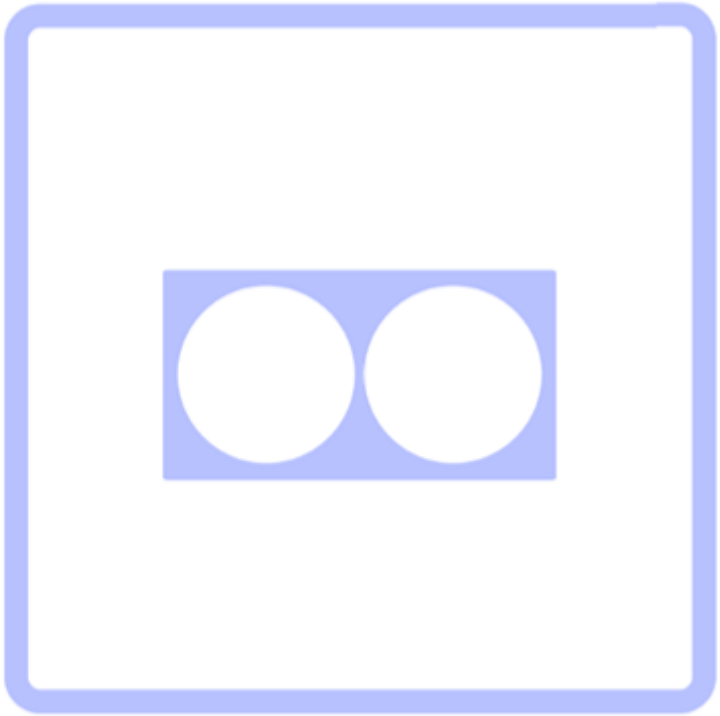

What numicon piece is this?

Can you write this number?

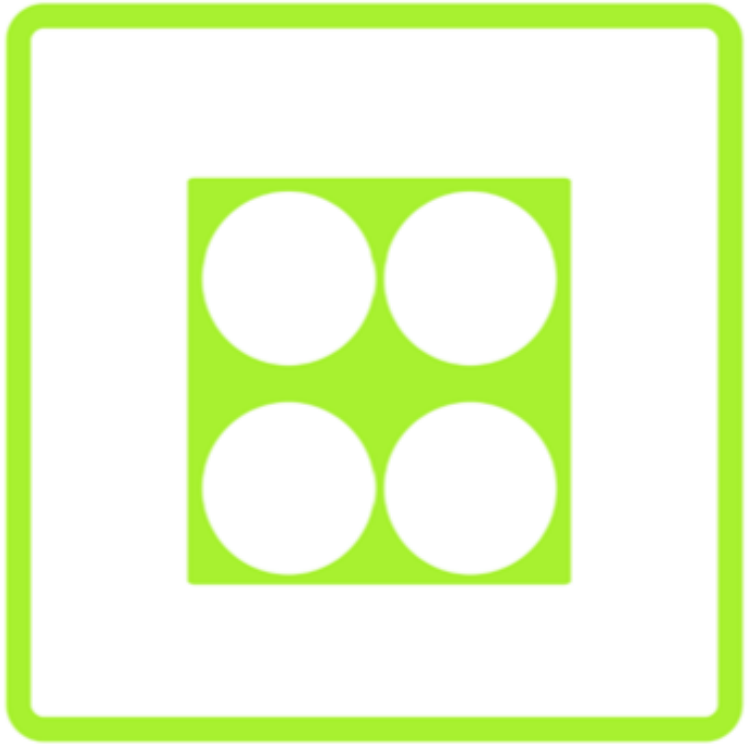

What numicon piece is this?

Can you write this number?

What numicon piece is this?

Can you write this number?

Activity.

- In your home learning books can you write your numbers 1-5 in order.

Don’t forget to email your work to your teacher!

- ra@hortongrangeacademy.co.uk –Miss Bedford
- rb@hortongrangeacademy.co.uk – Mrs Bibi
  rc@hortongrangeacademy.co.uk – Miss Goodwin

Day 2

- One more

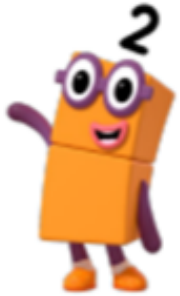

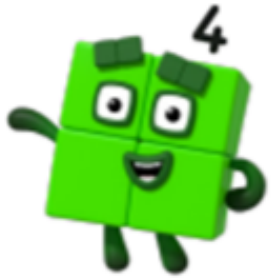

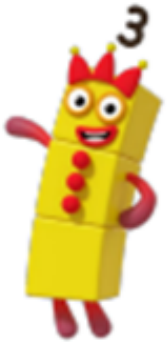

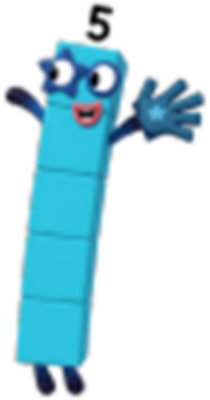

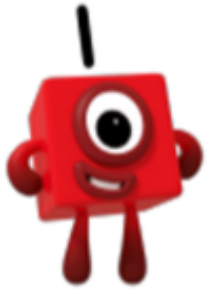

Can you count to 5?

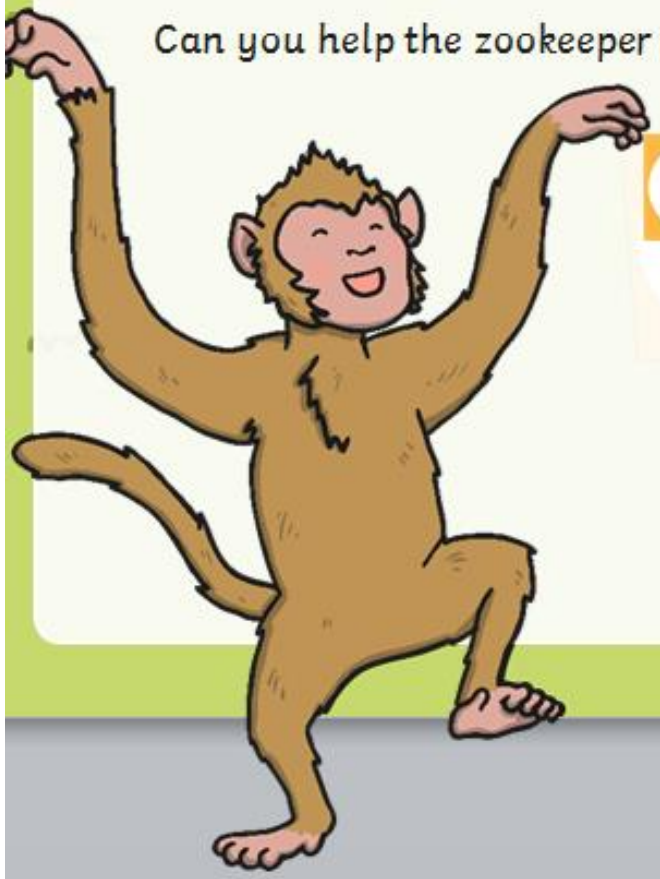

Today, the zookeeper is trying to count the animals in each enclosure but the cheeky 'more than' monkey is there.

Every time the zookeeper arrives at an animal enclosure and counts the animals, the 'more than' monkey adds one more.

Can you help the zookeeper work out what one more will be?

twinkl.com

How many frogs are there?

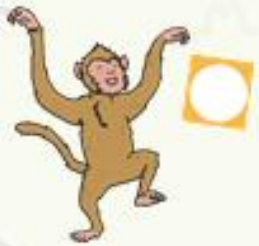

Oh no! The 'more than' monkey is going to add one more.
What is one more than 1?

Reveal Answer

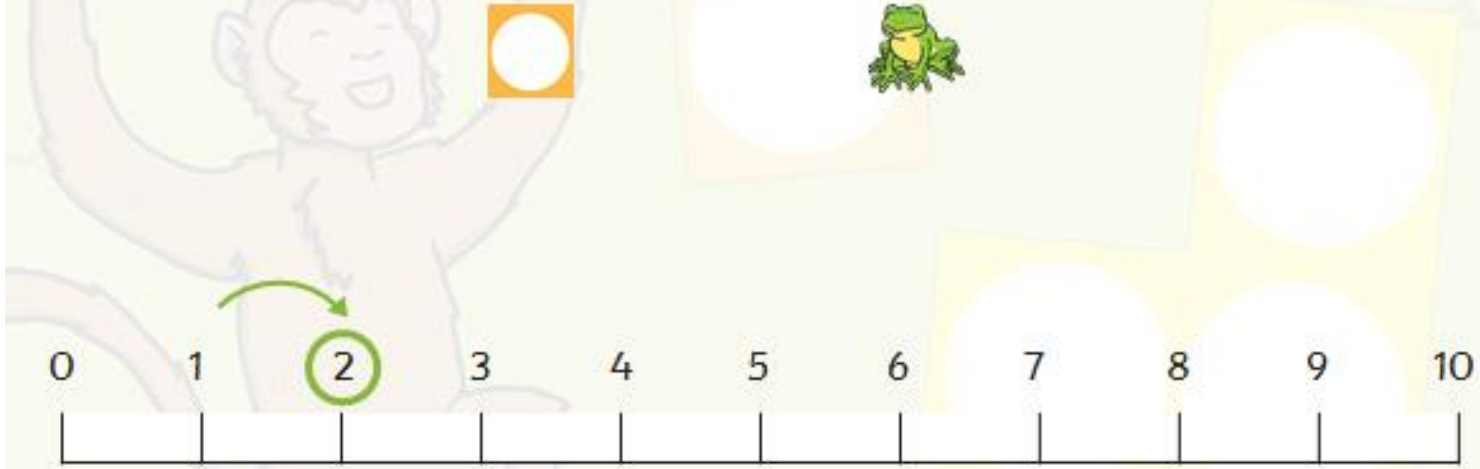

How many frogs are there?

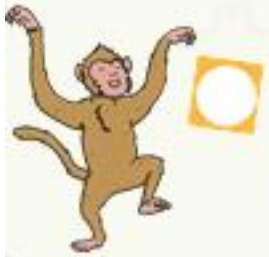

Oh no! The 'more than' monkey is going to add one more.
What is one more than 1?

Reveal Answer

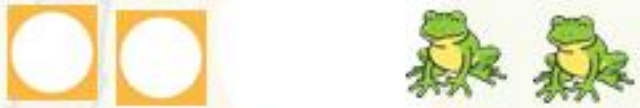

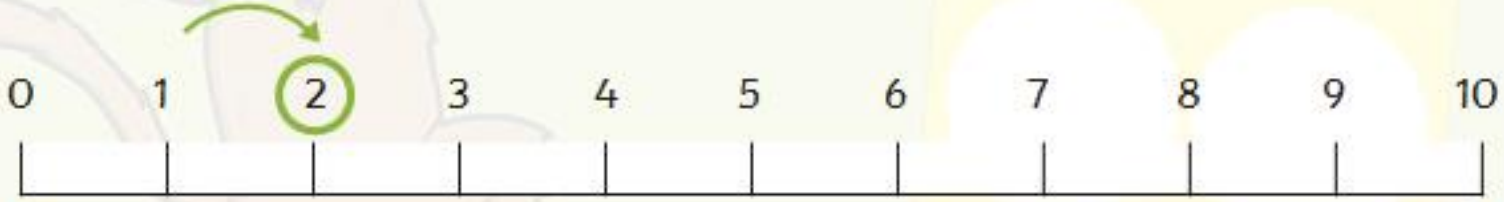

One more than 1 is 2.

How many snakes are there?

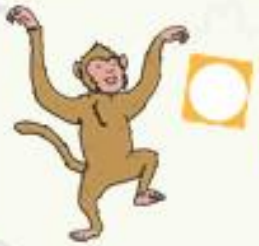

Oh no! The 'more than' monkey is going to add one more.
What is one more than 2?

Reveal Answer

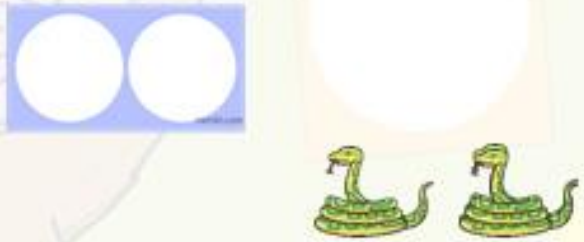

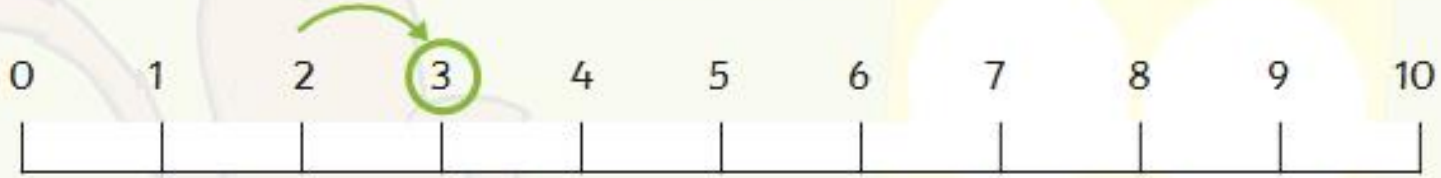

How many snakes are there?

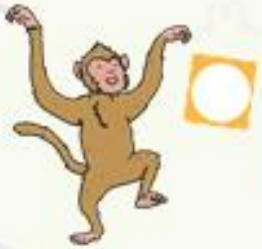

Oh no! The 'more than' monkey is going to add one more.
What is one more than 2?

Reveal Answer

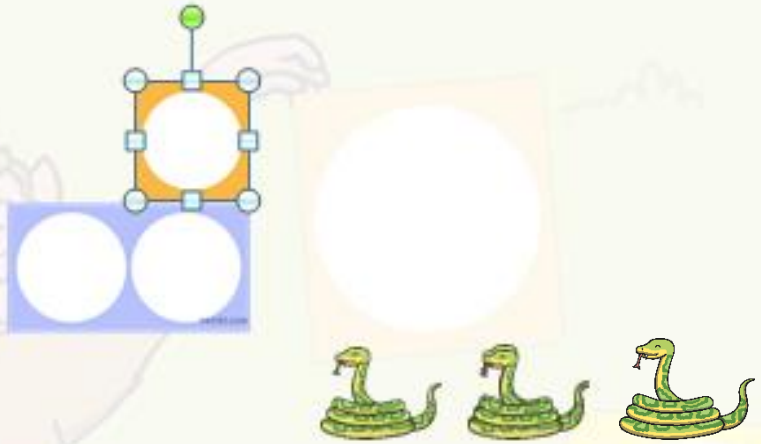

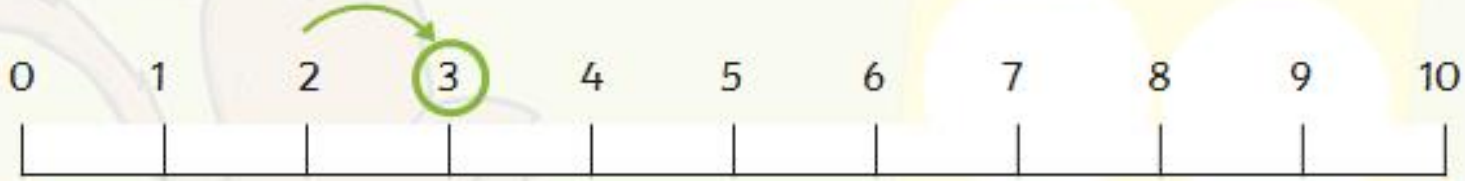

One more than 2 is 3.

twinkl.co

Now play the one more bug catcher game.

- https://pbskids.org/curiousgeorge/busyday/bugs/

Day 3

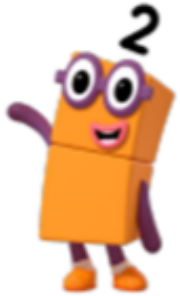

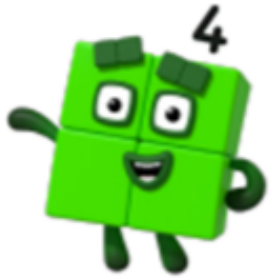

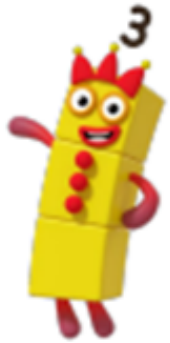

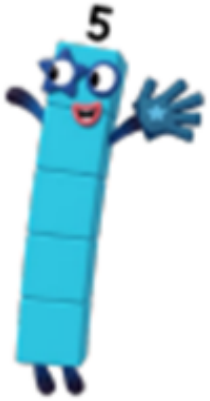

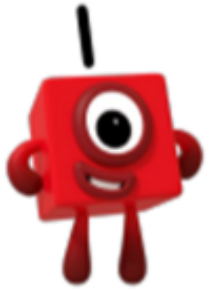

Can you count to 5?

Can you remember what one more than 2 is?

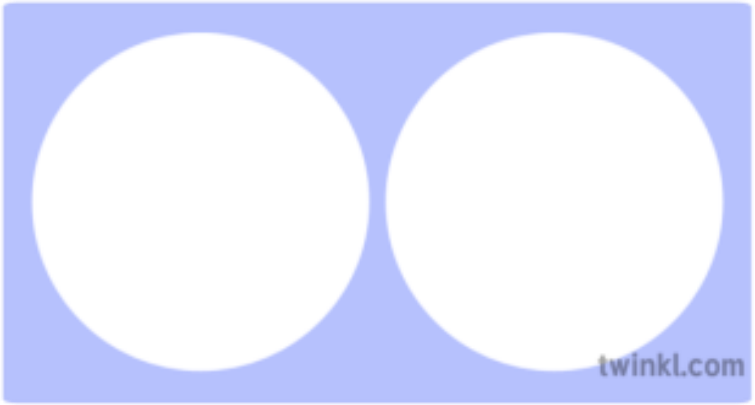

Number 3 – Well done!

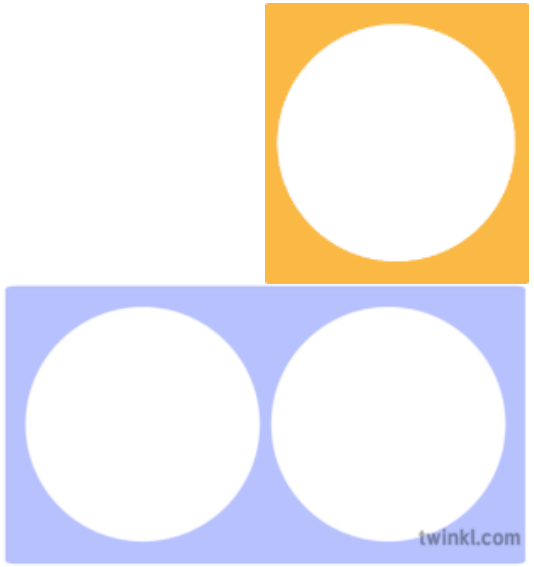

Let’s practise again…

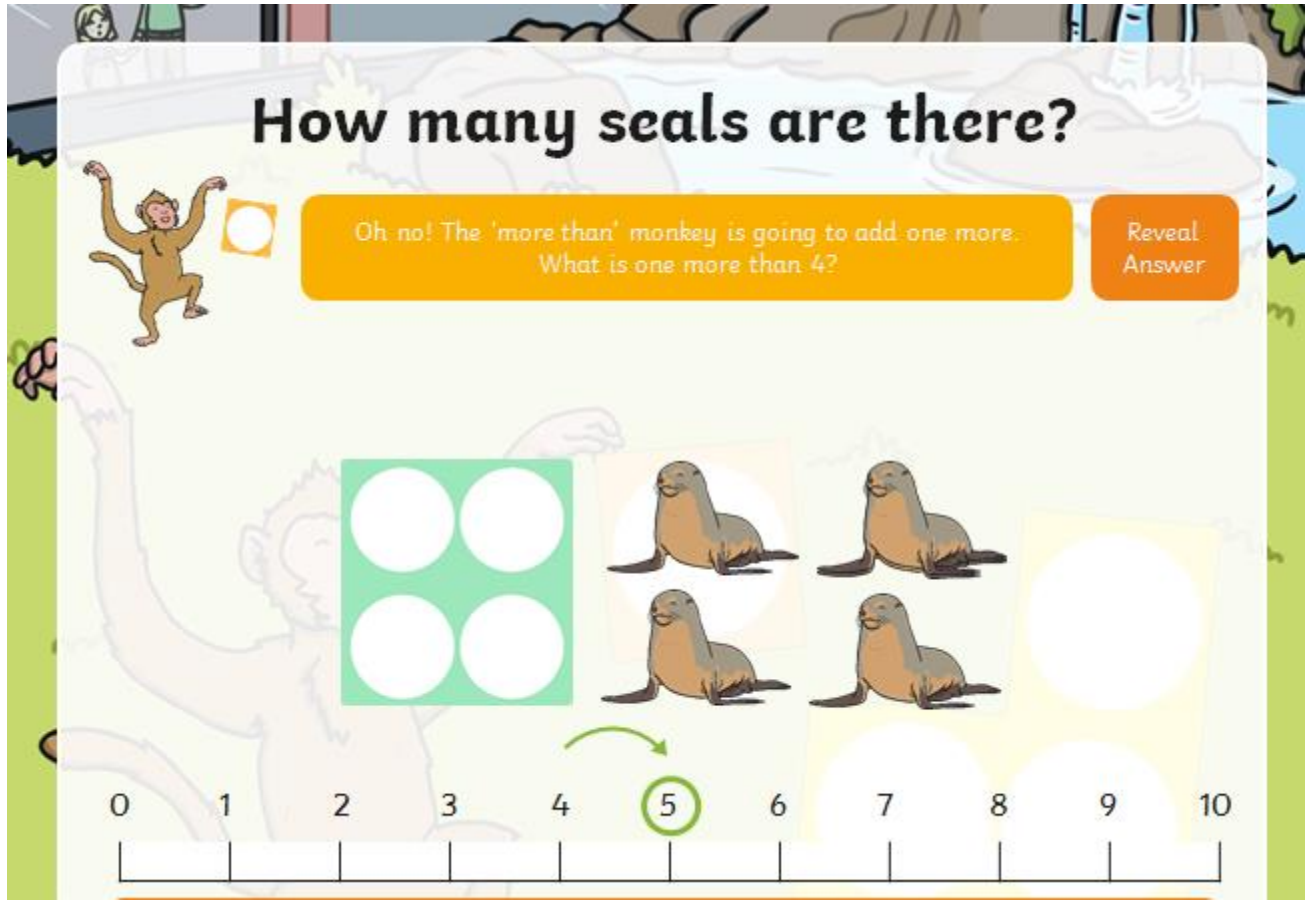

How many seals are there?

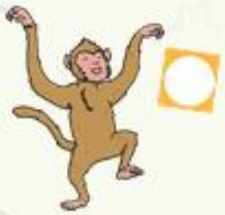

Oh no! The 'more than' monkey is going to add one more.
What is one more than 4?

Reveal Answer

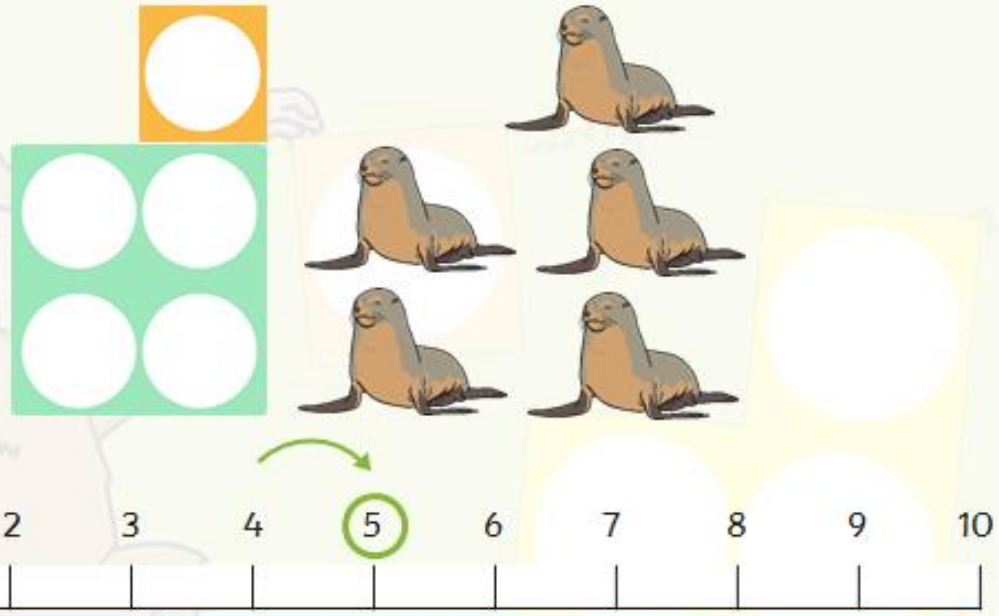

One more than 4 is 5.

Now play the one more bug catcher game.

- https://pbskids.org/curiousgeorge/busyday/bugs/

Don’t forget to email your work to your teacher!

- ra@hortongrangeacademy.co.uk –Miss Bedford
- rb@hortongrangeacademy.co.uk – Mrs Bibi
  rc@hortongrangeacademy.co.uk – Miss Goodwin

Day 4

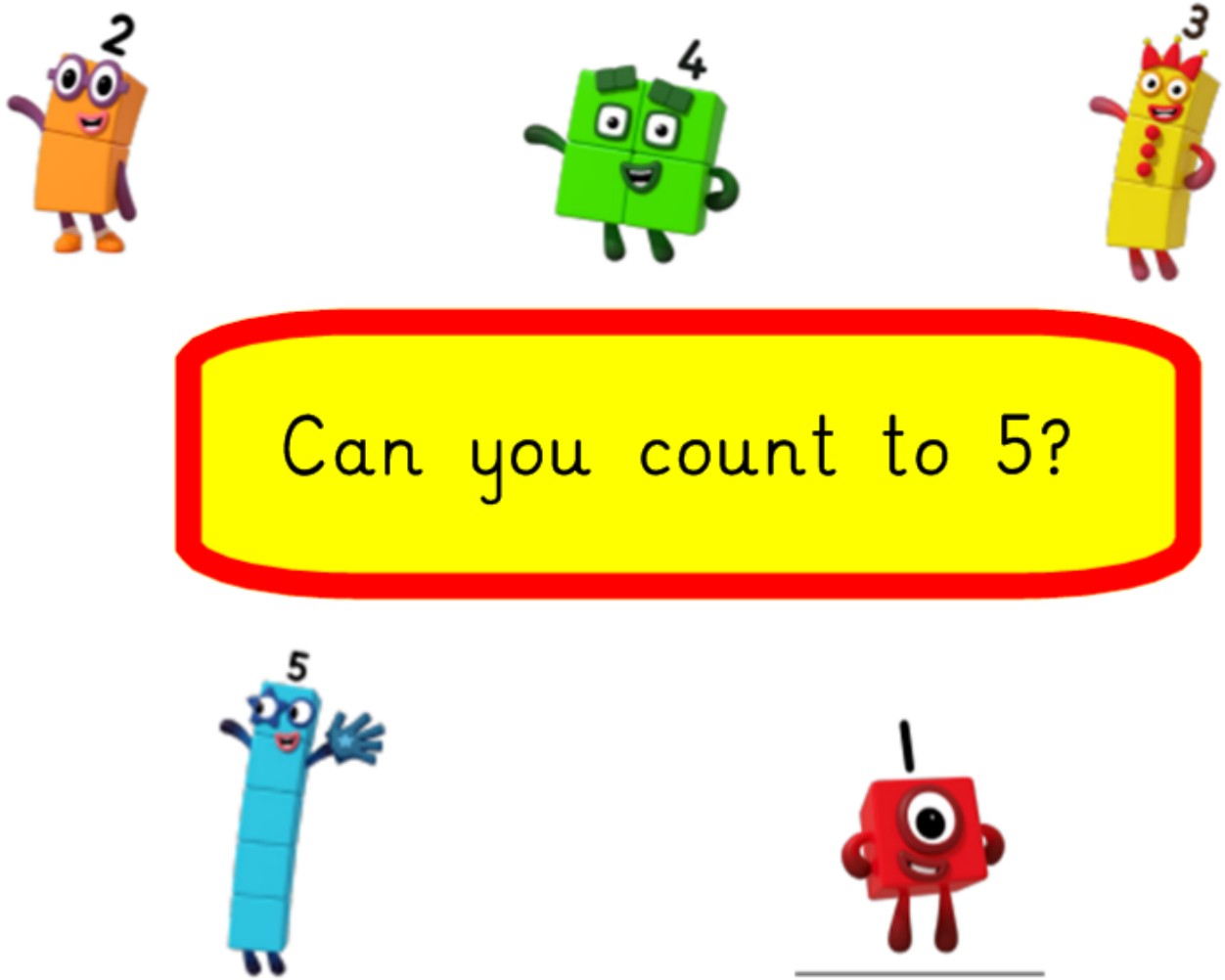

Can you remember what one more than 3 is?

Number 4 – Well done!

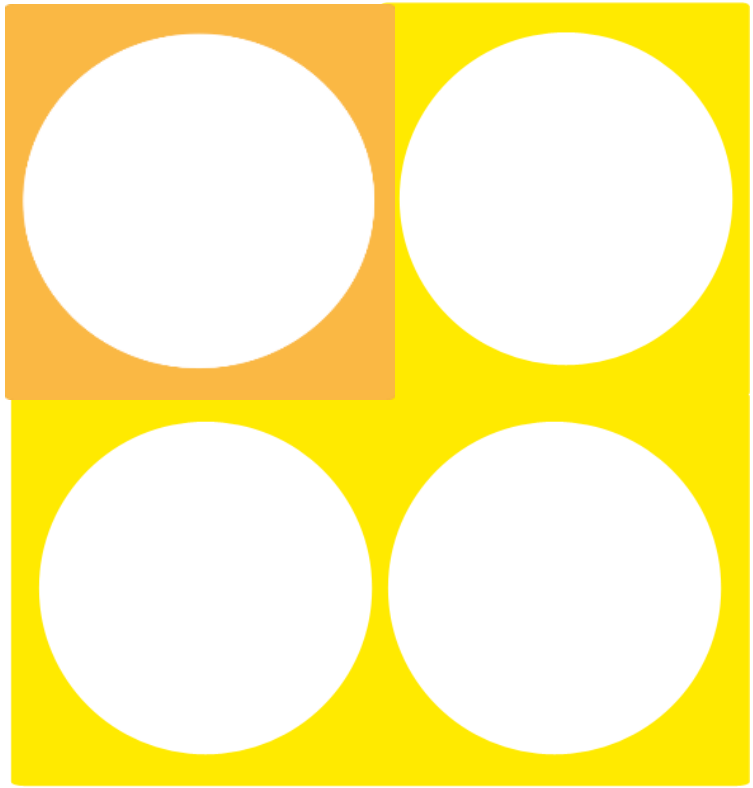

Can you find one more than each of these numbers?

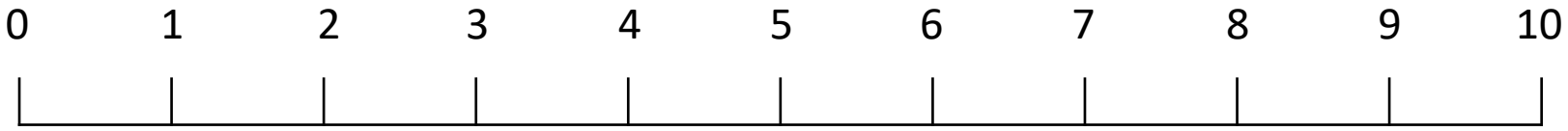

- 1
- 2
- 4
- 5

Don’t forget to email your work to your teacher!

- ra@hortongrangeacademy.co.uk –Miss Bedford
- rb@hortongrangeacademy.co.uk – Mrs Bibi
  rc@hortongrangeacademy.co.uk – Miss Goodwin

Day 5

•

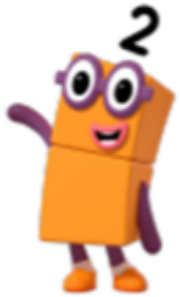

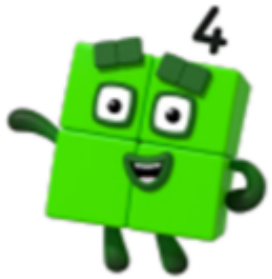

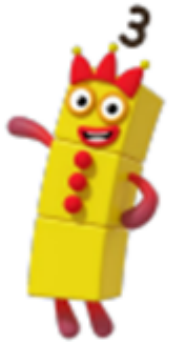

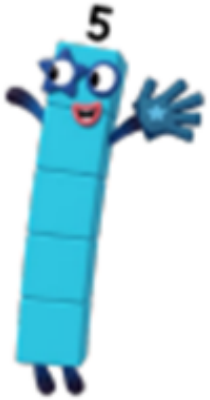

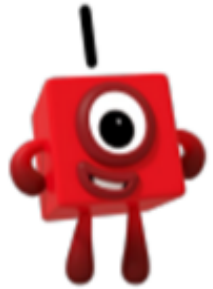

Can you count to 5?

Can you remember what one more than 4 is?

Number 5- Well done!

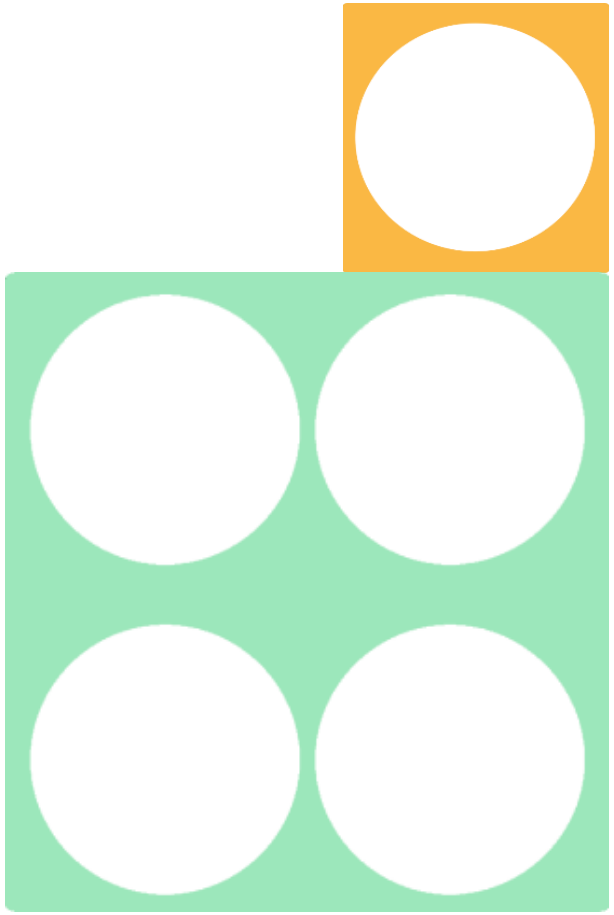

Can you find one more than each of these numbers?

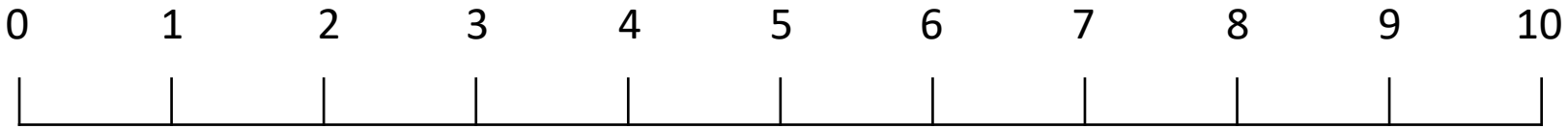

- 3
- 2
- 1
- 0

Don’t forget to email your work to your teacher!

- ra@hortongrangeacademy.co.uk –Miss Bedford
- rb@hortongrangeacademy.co.uk – Mrs Bibi
  rc@hortongrangeacademy.co.uk – Miss Goodwin