Maths Home Learning

Week Beginning 08.02.2021

This week…

- Day 1 – Recapping numbers to 10
- Day 2 – Ordering pictures to 10
- Day 3 – Finding numbers to 10
- Day 4 - Ordering numbers to 10
- Day 5 - Ordering numbers to 10

Click on the link below to watch Mrs Wilson teaching Day 1 Maths!

https://youtu.be/hJeiPgqL4Z4

Day 1

Recapping numbers to 10

Can you count to 10?

0 1 2 3 4 5 6 7 8 9 10

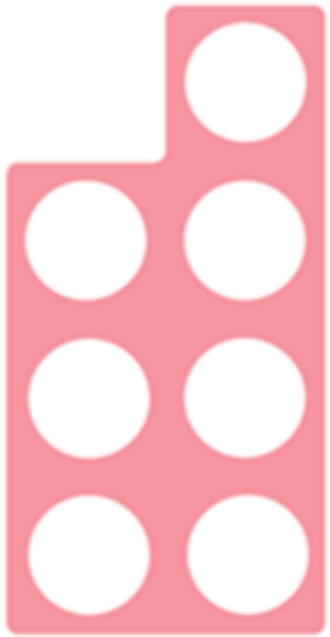

What numicon piece is this?

Can you write this number?

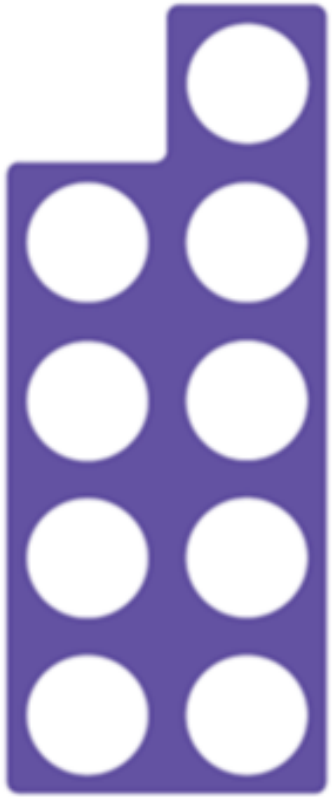

What numicon piece is this?

Can you write this number?

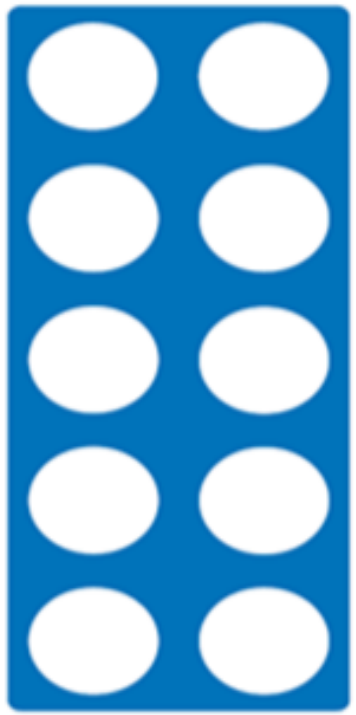

What numicon piece is this?

Can you write this number?

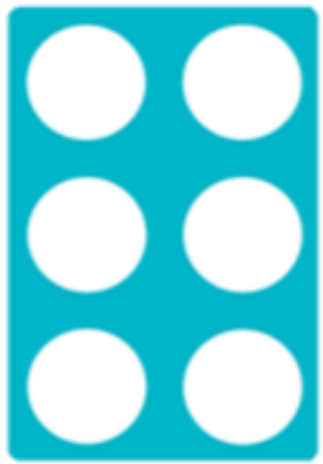

What numicon piece is this?

Can you write this number?

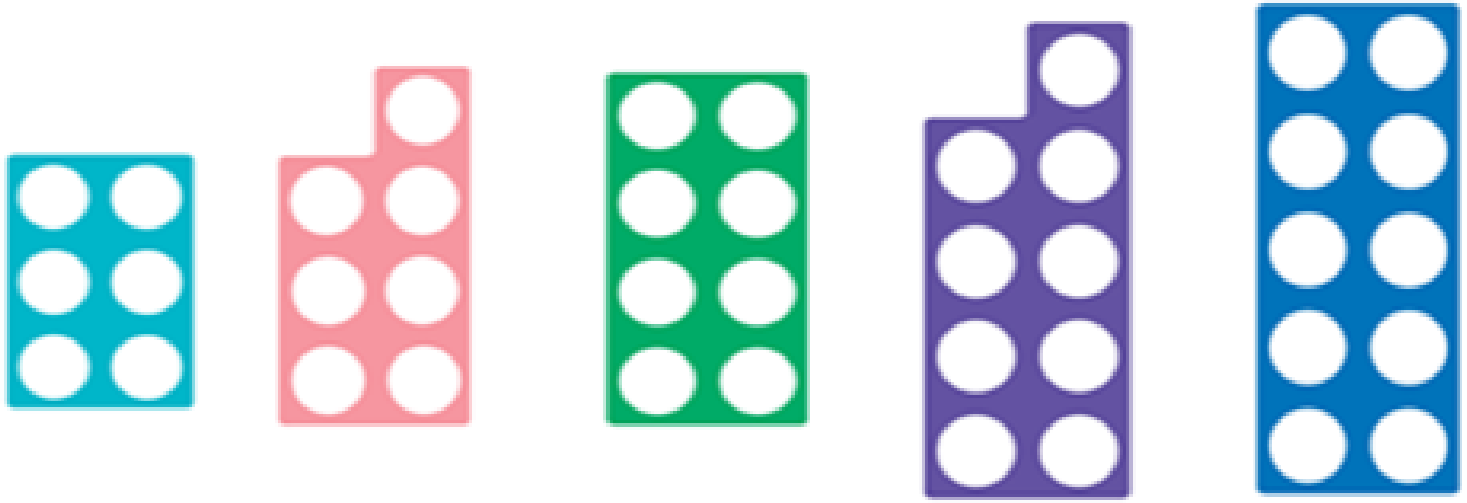

Can you match the numicon pieces with the correct number?

7 9 8 10 6

Task: Writing numbers to 10

You will need:

$\frac{1}{4}$ bag of rice

Tray or Large plate

Method:

Put the dried rice on the tray/plate.

Using your finger write the numbers 1 – 10 in the tray. Use the numbers below to help you.

0 1 2 3 4 5 6 7 8 9 10

Further Challenge:

In your home learning books can you write your numbers 1-10 in order.

1 2 5

6 4 8 10

3 7 9

Click on the link below to watch Mrs Wilson teaching Day 2 Maths!

https://youtu.be/gvAiWnyoxpI

Day 2

- Ordering pictures to 10.

Can you count to 10?

0 1 2 3 4 5 6 7 8 9 10

How many objects can you see?

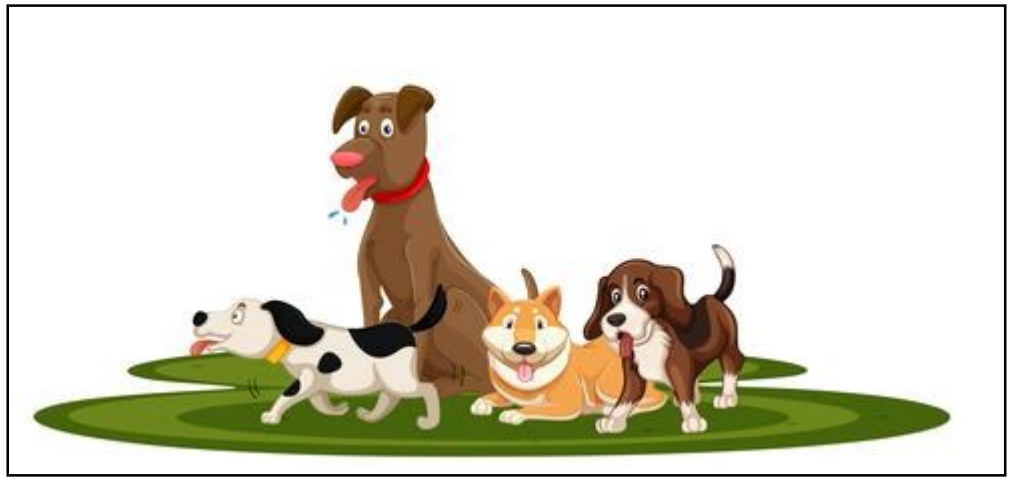

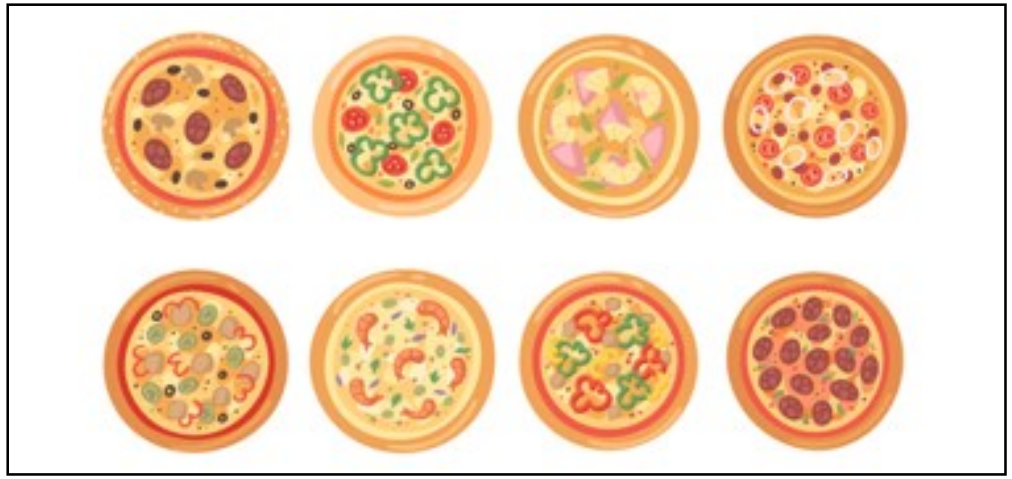

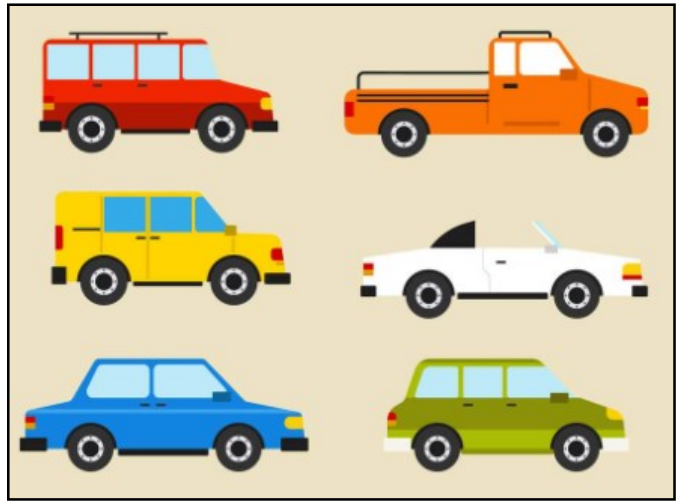

Task:

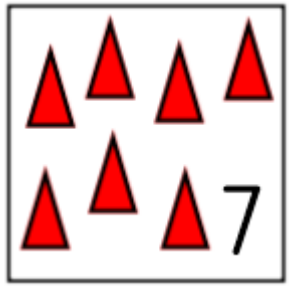

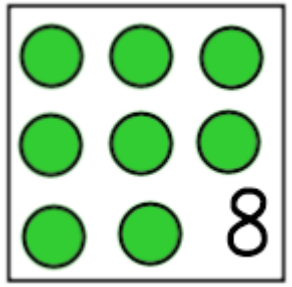

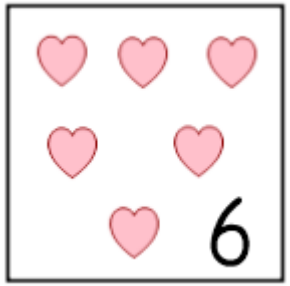

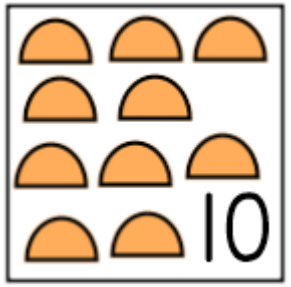

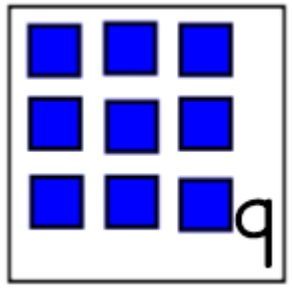

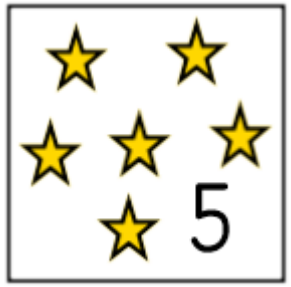

Can you order these pictures from smallest to biggest?

Click on the link below to watch Mrs Wilson teaching Day 3 Maths!

https://youtu.be/d_u9oENC_Yw

Day 3 Finding numbers to 10.

Can you point to the number 6?

Can you point to the number 9 ?

Can you point to the number 7 ?

10	6	4	1	3
0	6	8	10	2
1	9	10	6	8
2	10	4	7	5

Let's Play a Game!

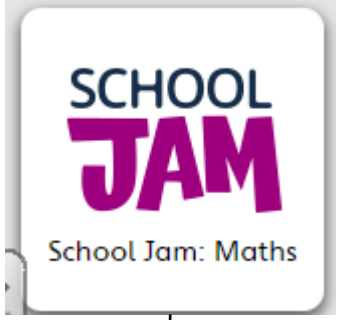

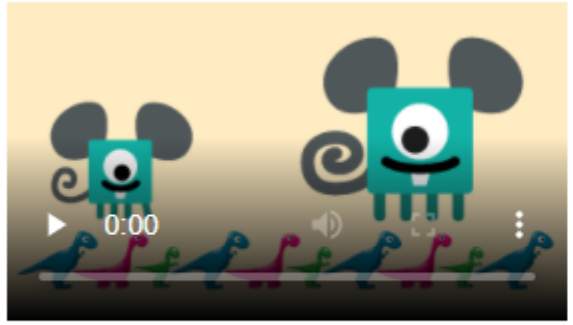

Login to your School Jam App and find the Treasure Counting Game to play!

Treasure counting

Children and parents practise counting to 10 using treasures from around the house.

10 minutes

Practical activity

Linked Resources: Transcript

Objective: Children count reliably with numbers from 1 to 20, place them in order

> More Info

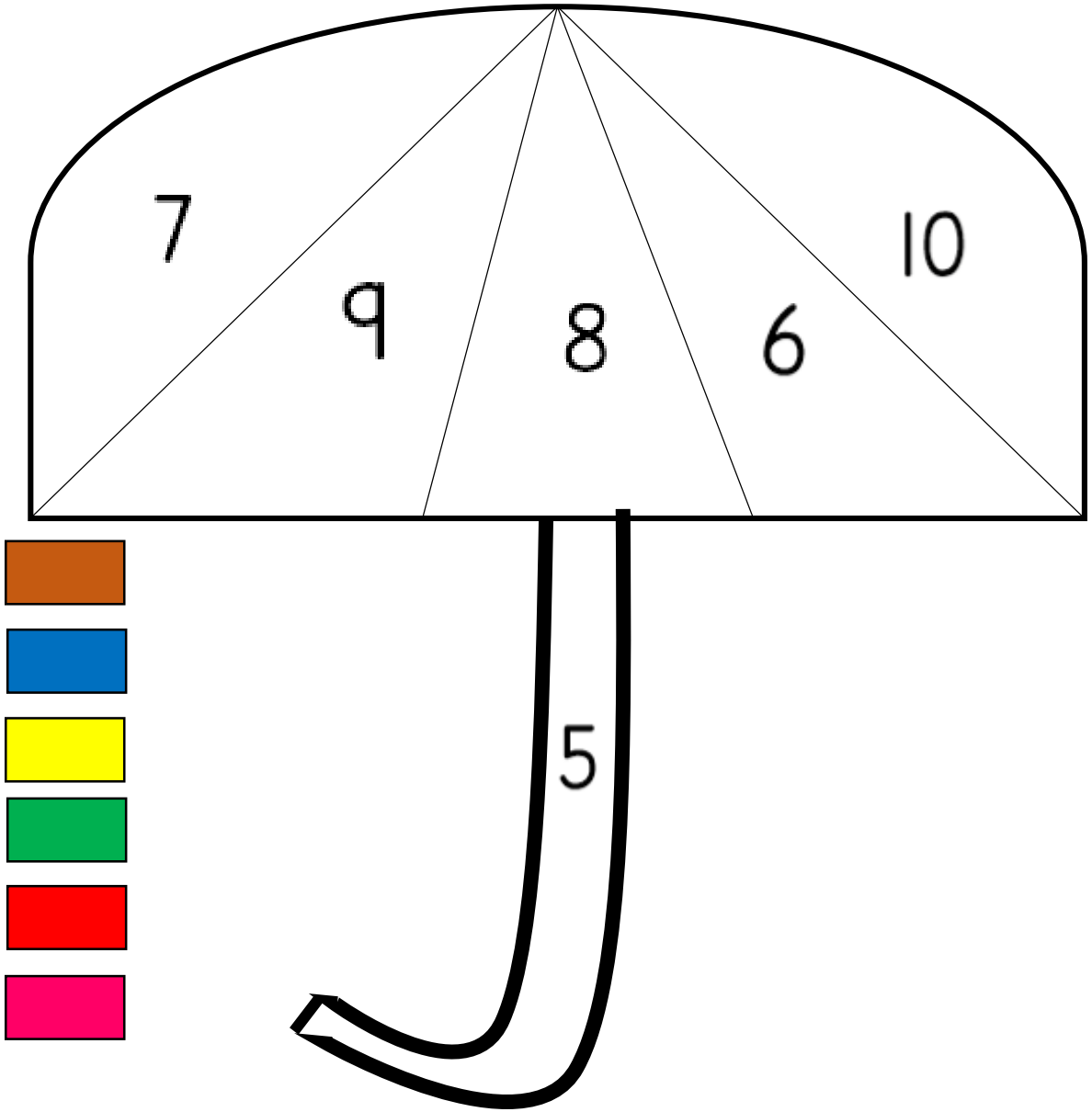

Draw this picture into your book and colour each section in the correct colours.

Colour 5 in brown

Colour 6 in blue

Colour 7 in yellow

Colour 8 in green

Colour 9 in red

Colour 10 in pink

Click on the link below to watch Mrs Wilson teaching Day 4 Maths!

https://youtu.be/YScZ-FVN1h0

Day 4

- Ordering numbers to 10.

Can you count to 10?

0 1 2 3 4 5 6 7 8 9 10

Let's put these numicon pieces in order!

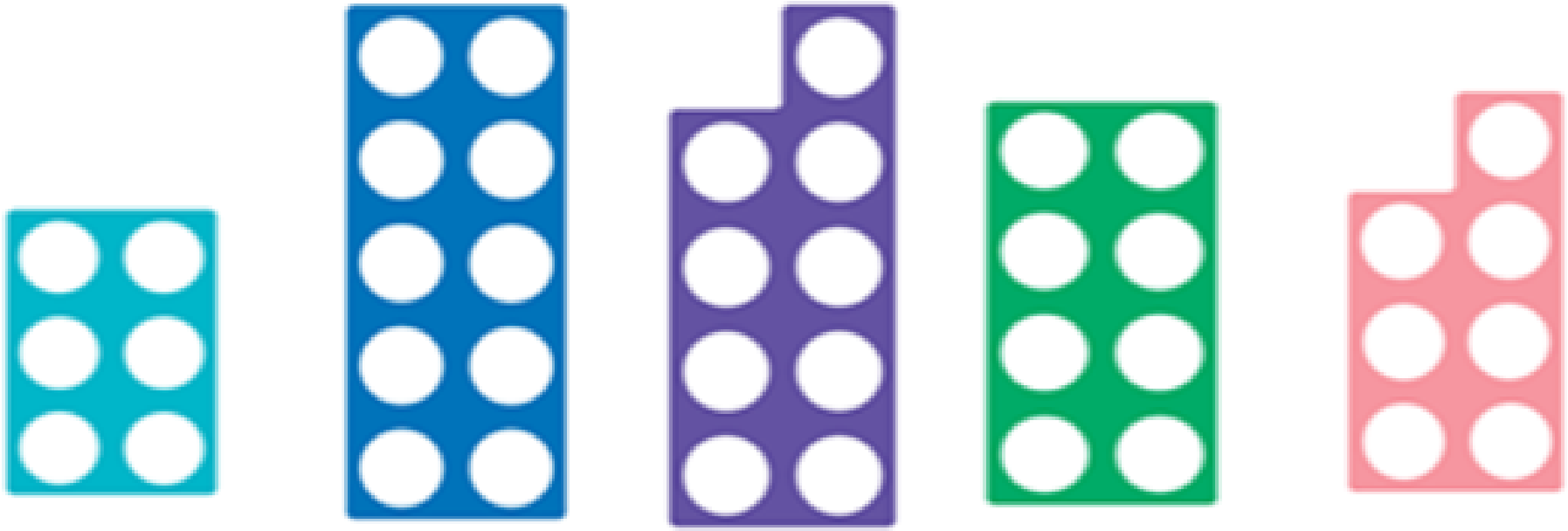

Smallest Biggest

Well done! These numicon pieces are now in order from smallest to biggest!

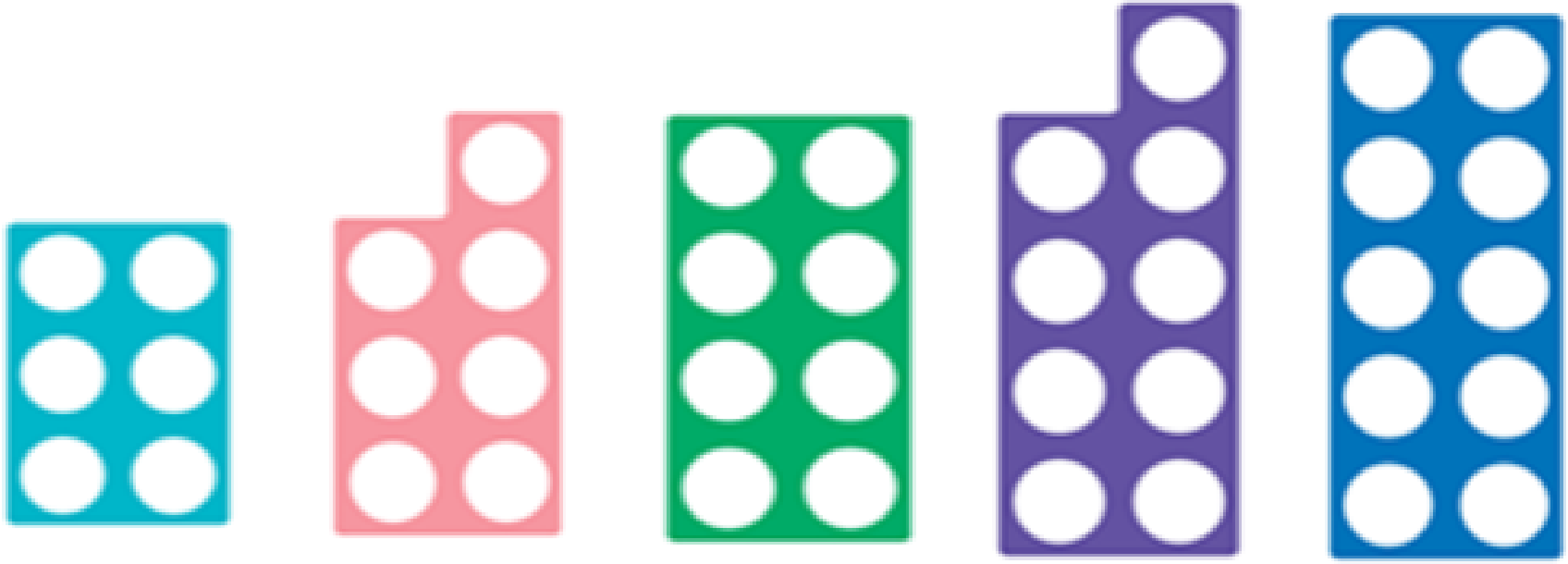

Smallest

Biggest

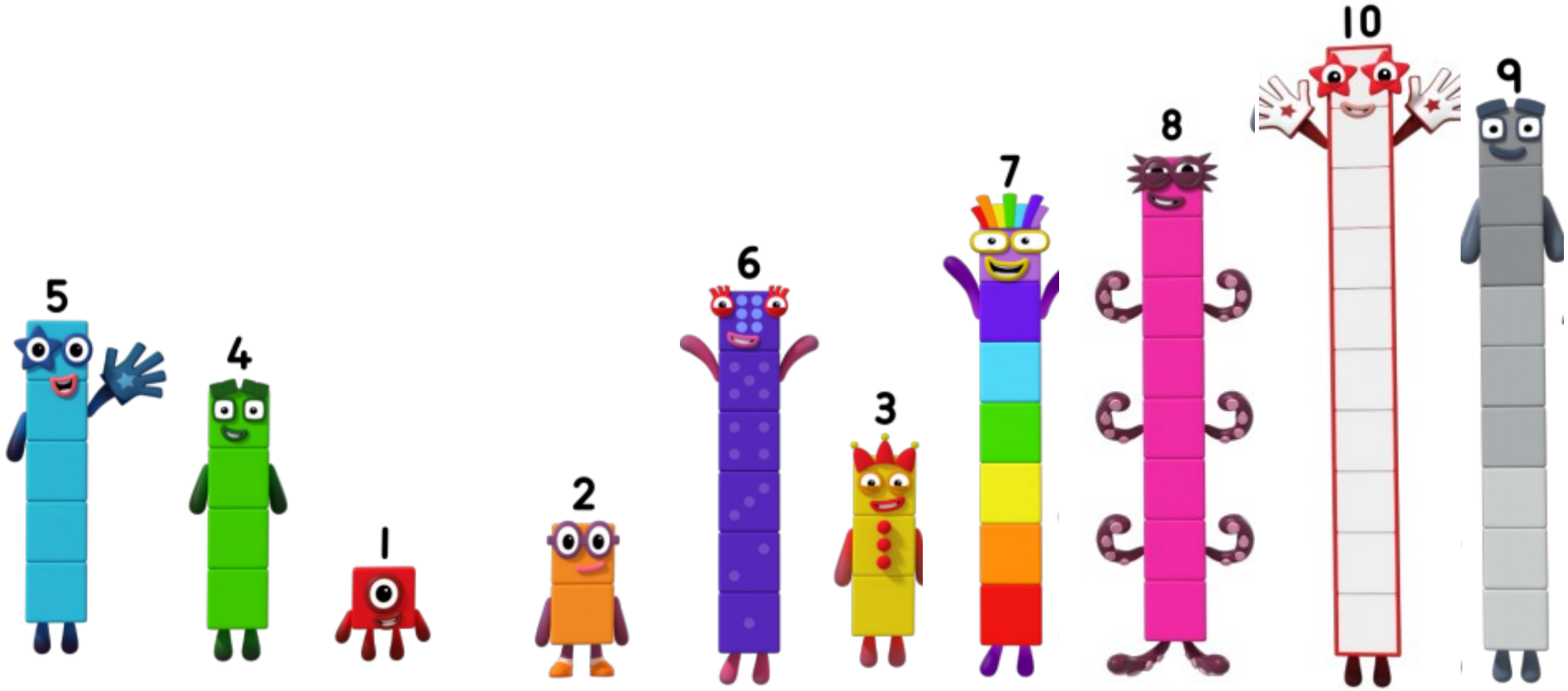

Task:
Write these numbers in the correct order in your book.

Click on the link to watch Mrs Wilson teaching Day 5 Maths!

https://youtu.be/k_1V448PCEU

Day 5 Ordering numbers to 10 .

Can you count to 10?

0 1 2 3 4 5 6 7 8 9 10

Let's put these numicon pieces in order!

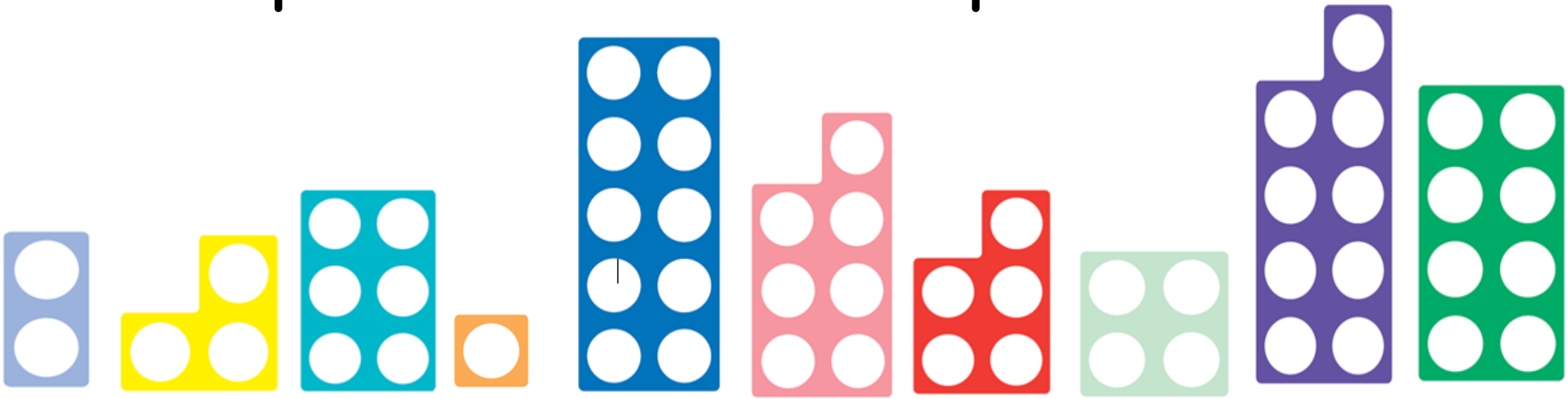

Smallest

Biggest

Well done! These are now in the correct order from smallest to biggest!

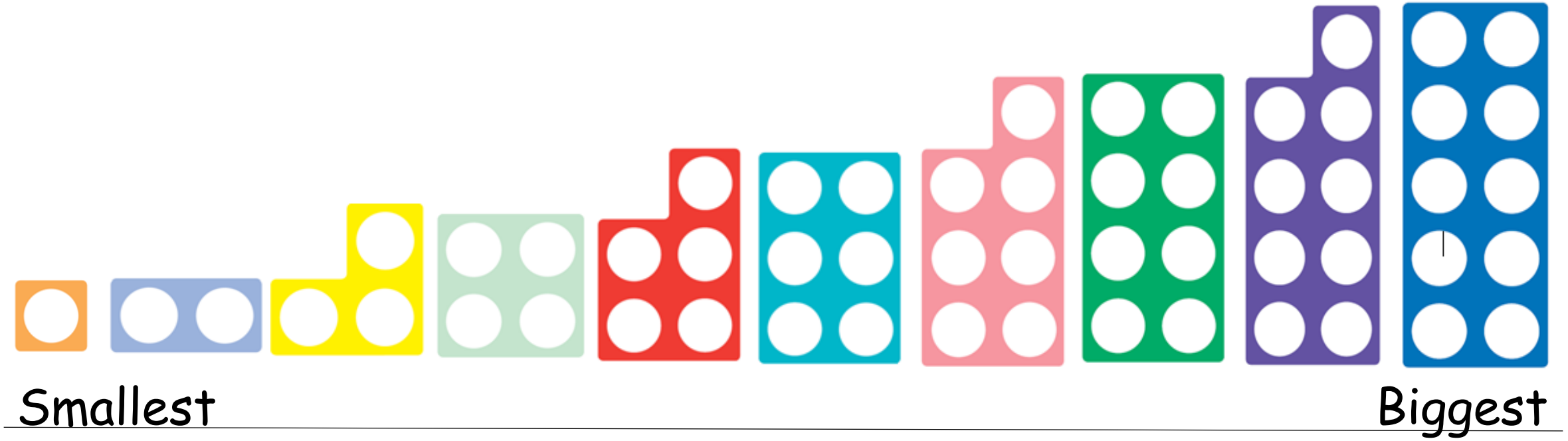

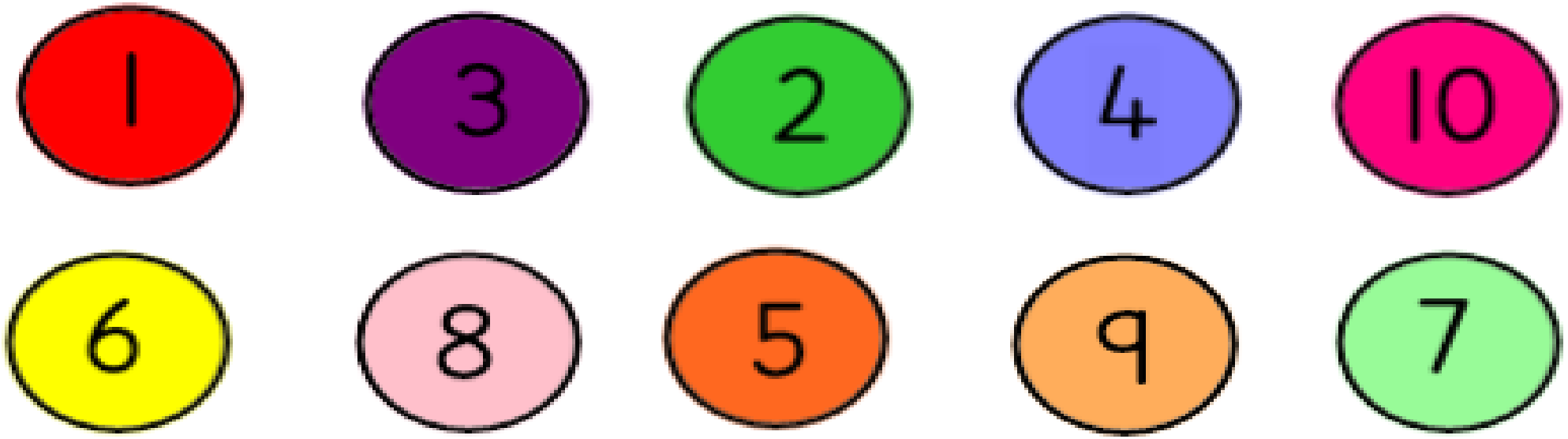

Task:
Write these numbers in the correct order in your book.

Smallest → Biggest

Now click on the link to complete the Maths Quiz!

https://forms.office.com/Pages/ResponsePage.aspx?id=jp2v5jm_FEyFW3PuNqNMc8rZrUVjrd9LotegLP6zgHRURTBHNlhSSk80WkRKSUNXOVJMSkNNRlBRTi4u

Don’t forget to email your work to your teacher!

ra@hortongrangeacademy.co.uk –Miss Bedford

rb@hortongrangeacademy.co.uk – Miss Beaumont

rc@hortongrangeacademy.co.uk – Mrs Wilson